Examine each of the places shown in the collage of the Midwest. Also look at the map in Section 1 of your Student Edition to see the places where the tour will stop. If you could take a trip to any one place in the Midwest, which one would you most want to visit? Why? Write your answer below.

My Midwest Trip

© Teachers' Curriculum Institute

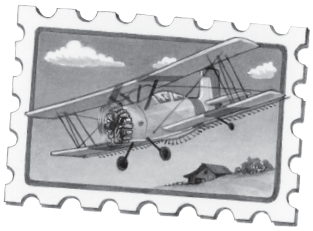

Use the spaces below to answer the questions on the Geography Challenge Cards. Write complete sentences. On the map, draw and label the feature that answers each question. Exchange your question with another pair of students until you have completed all the cards.

Question 1.

Question 2.

Question 3.

Question 4.

Question 5.

Question 6.

Question 7.

© Teachers' Curriculum Institute

Question 8.

Question 9.

Question 10.

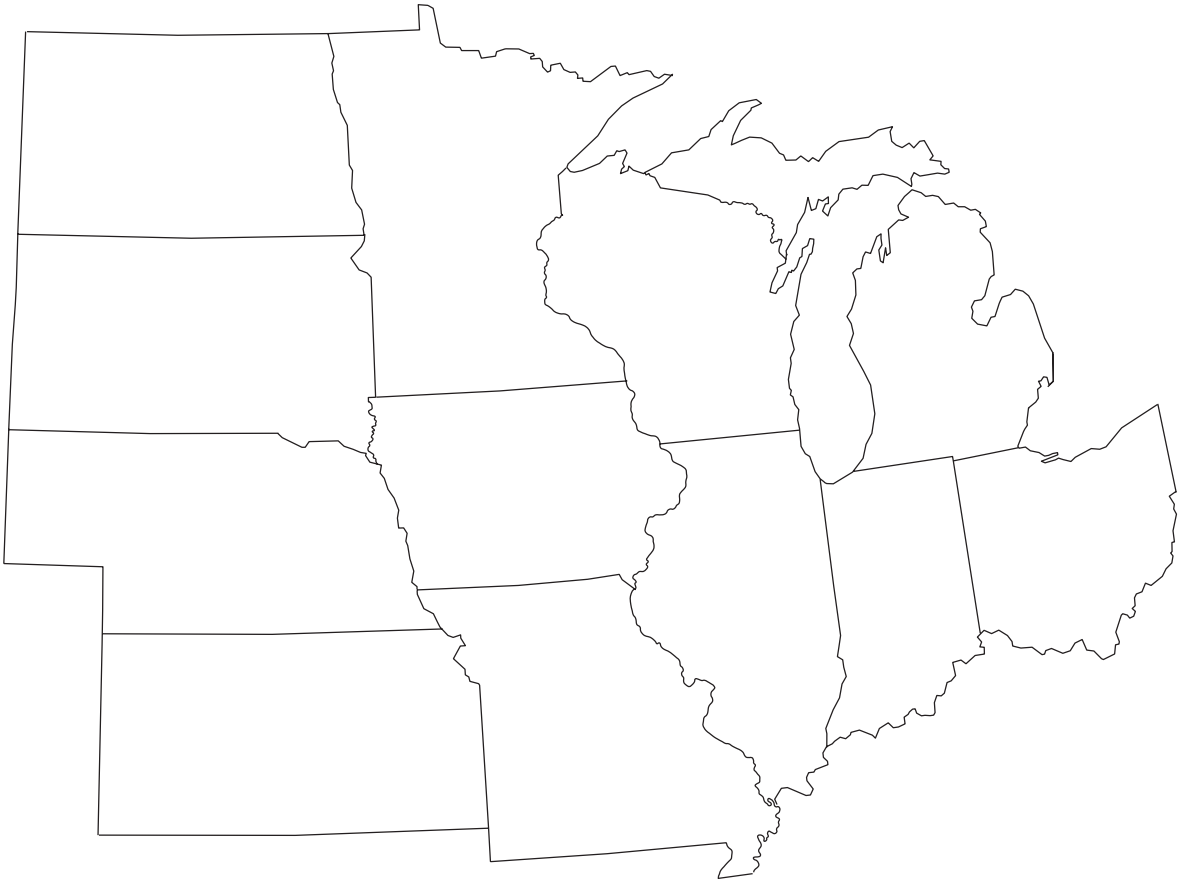

© Teachers' Curriculum Institute

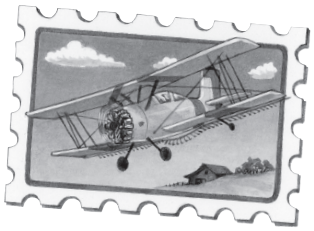

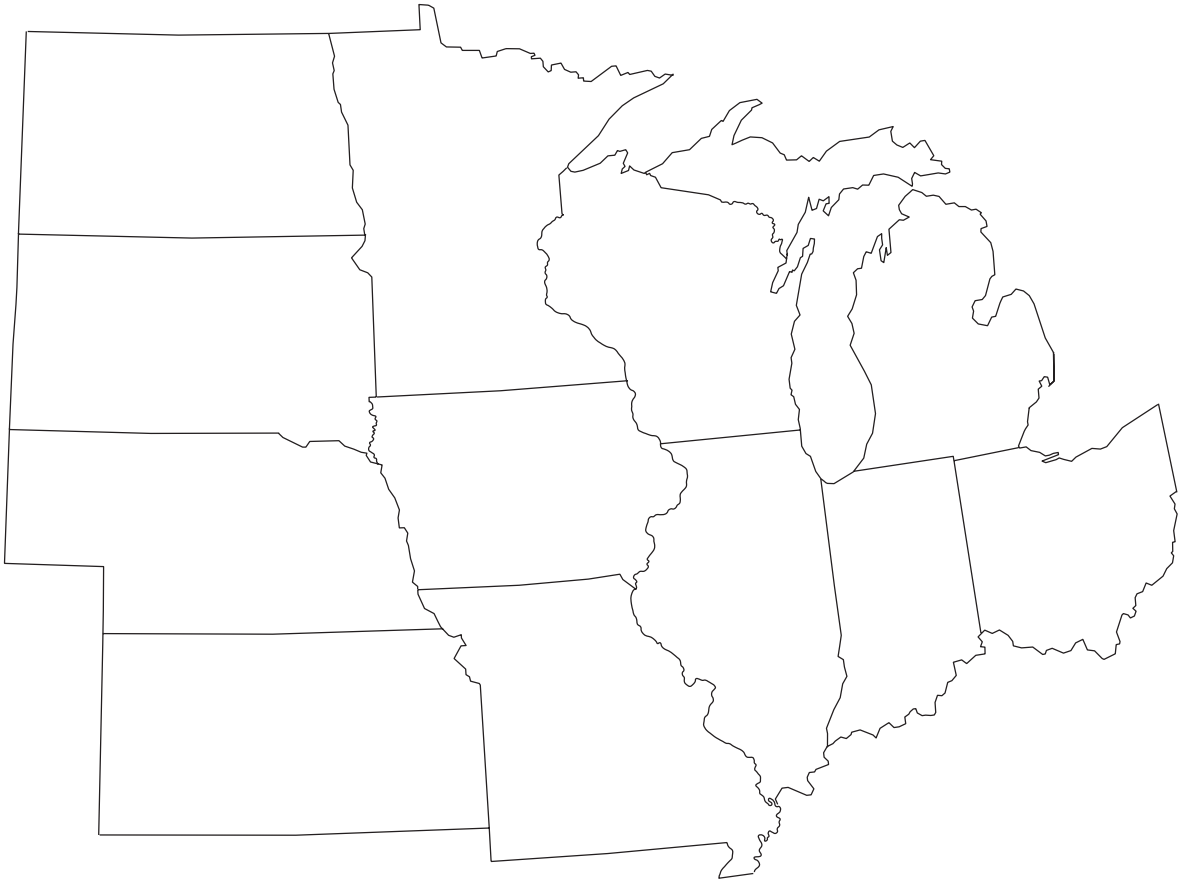

Your class is taking a tour of the Midwest region. The tour will take you to nine locations. As you move from site to site, draw a line on the map to show your route. After visiting each site, draw a symbol or an image at each location to show what you learned there.

© Teachers' Curriculum Institute

Using what you learned in your reading, write three journal entries dated 1943. Write them from the point of view of either a longtime Detroit resident or a newcomer to the city in 1943.

1. Write a one-paragraph journal entry about your job.

2. Write a one-paragraph journal entry about your daily life at home.

3. Write a one-paragraph journal entry about your community. You could include information about the people you know or information on the surroundings (such as the factories).

© Teachers' Curriculum Institute